INDIAN SCHOOL NIZWA - WORKSHEET

MATHEMATICS

CH-10 PATTERNS

Name: _____ Date: _____ Class: I Sec:___

Look at the pattern and complete:

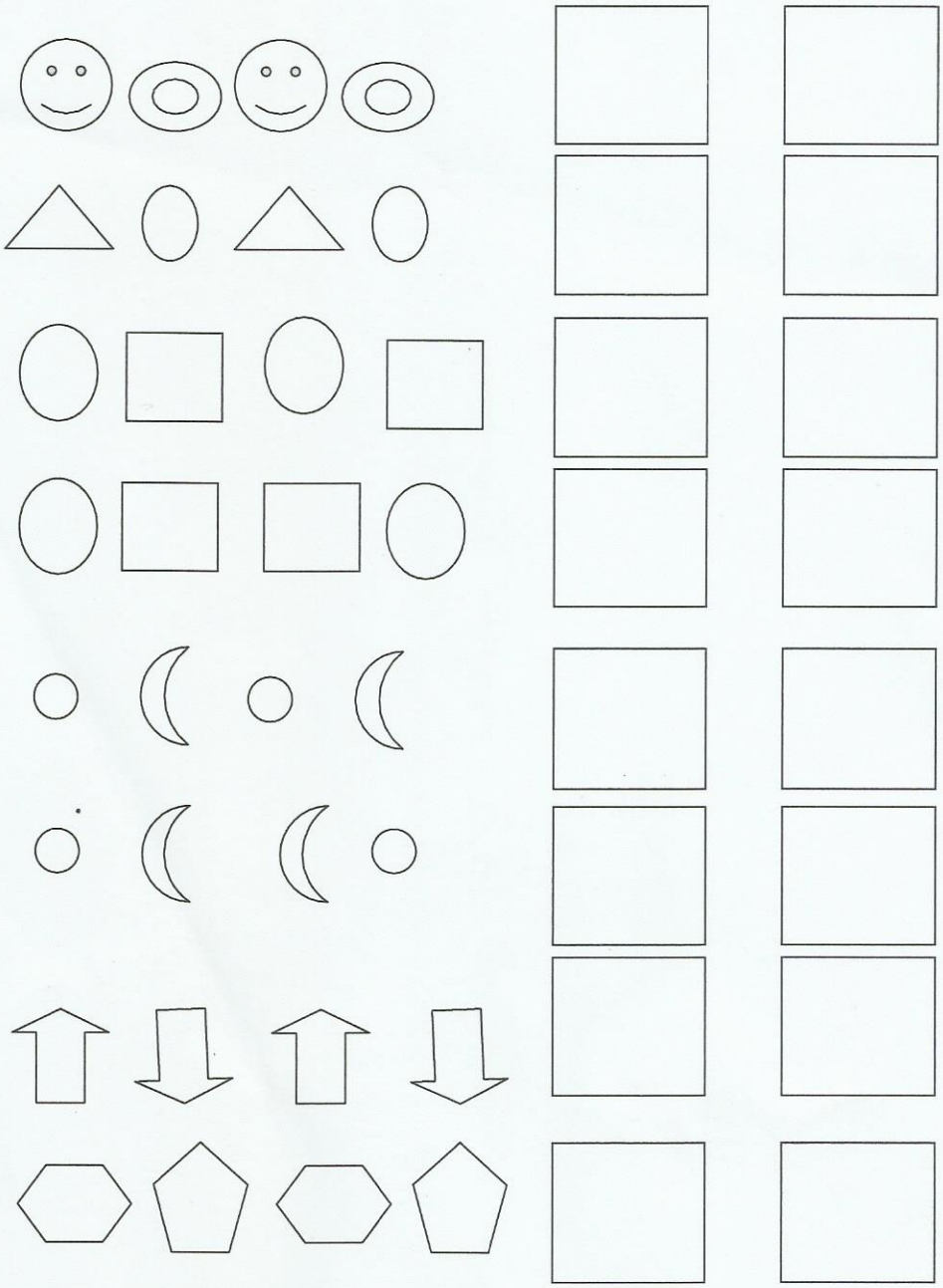

Complete the following patterns:

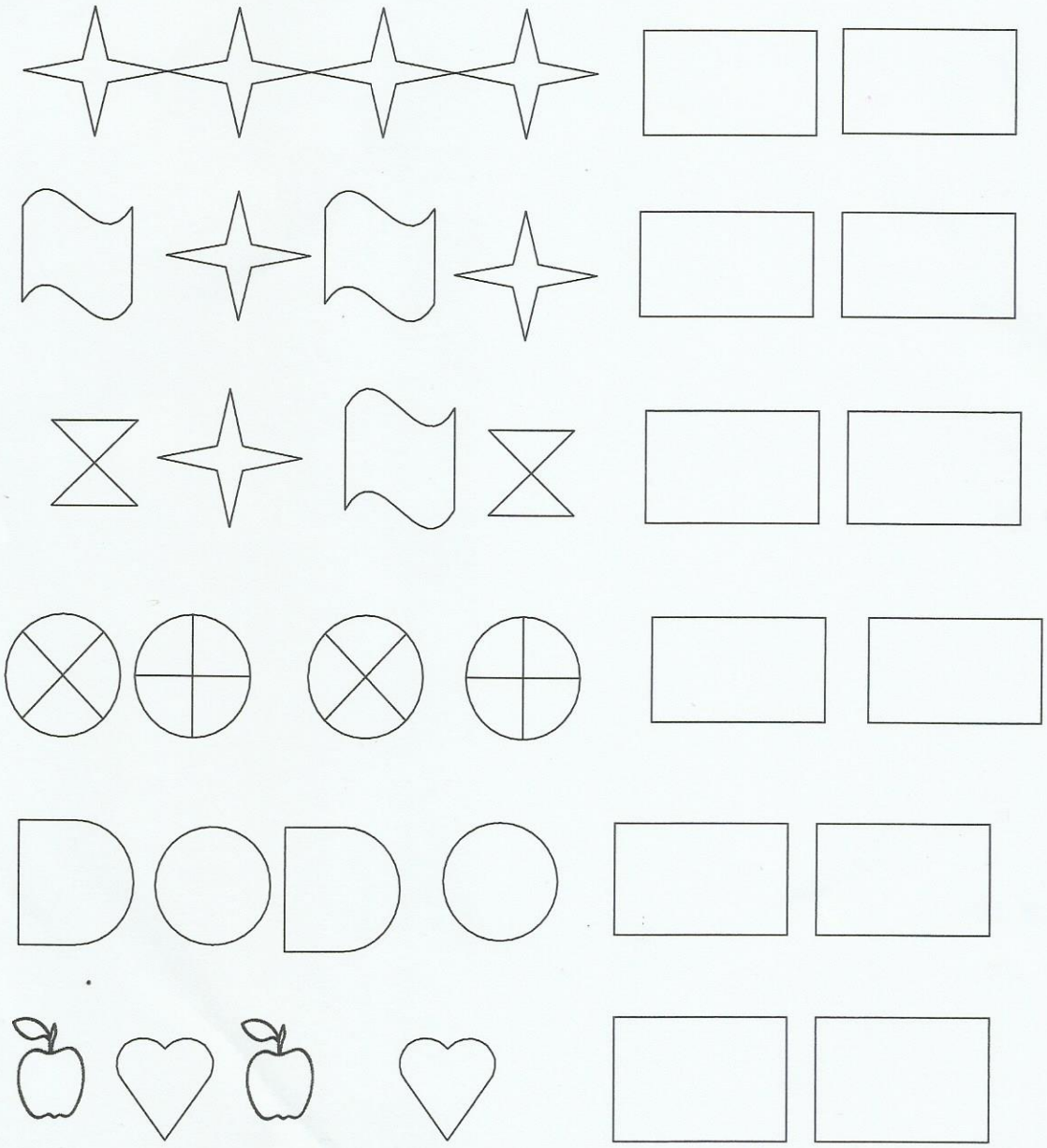